NAME _____ DATE _____

COUNTING OBJECTS BY TENS AND ONES

Count the objects and fill in the number bond and place value chart. Complete the number sentences by adding the tens and ones.

1)

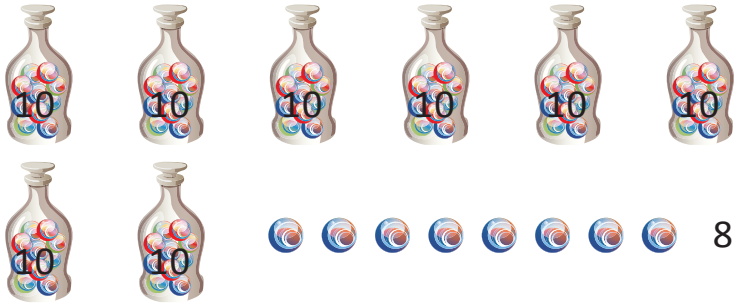

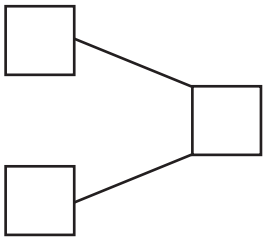

8 x 10 = 80

8 x 1 = 8

Tens	Ones

____ + ____ = ____.

____ tens + ____ ones = ____.

2)

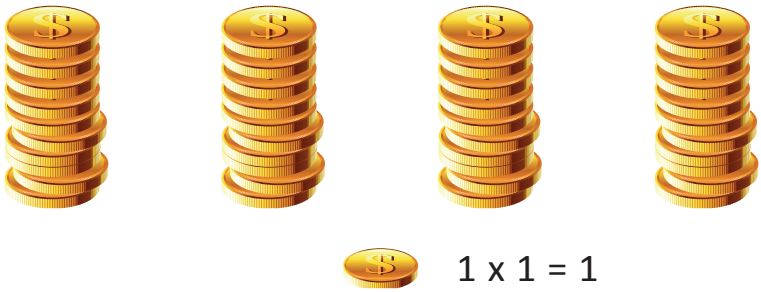

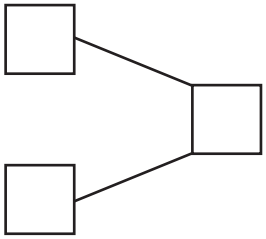

4 x 10 = 40

1 x 1 = 1

Tens	Ones

____ + ____ = ____.

____ tens + ____ ones = ____.

3)

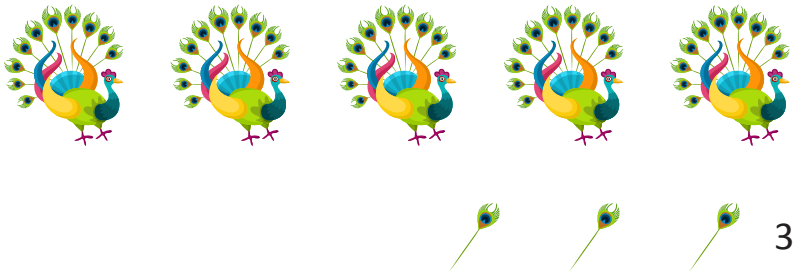

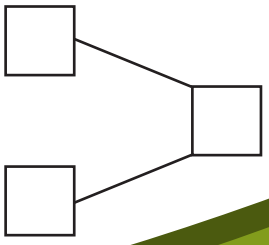

5 x 10 = 50

3 x 1 = 3

Tens	Ones

____ + ____ = ____.

____ tens + ____ ones = ____.

edubuzzkids.com © 2013. All Rights Reserved.